Images in Plane Mirrors Using Ray Diagrams

Locate the image for each of the following. **Use a ruler.**

1.

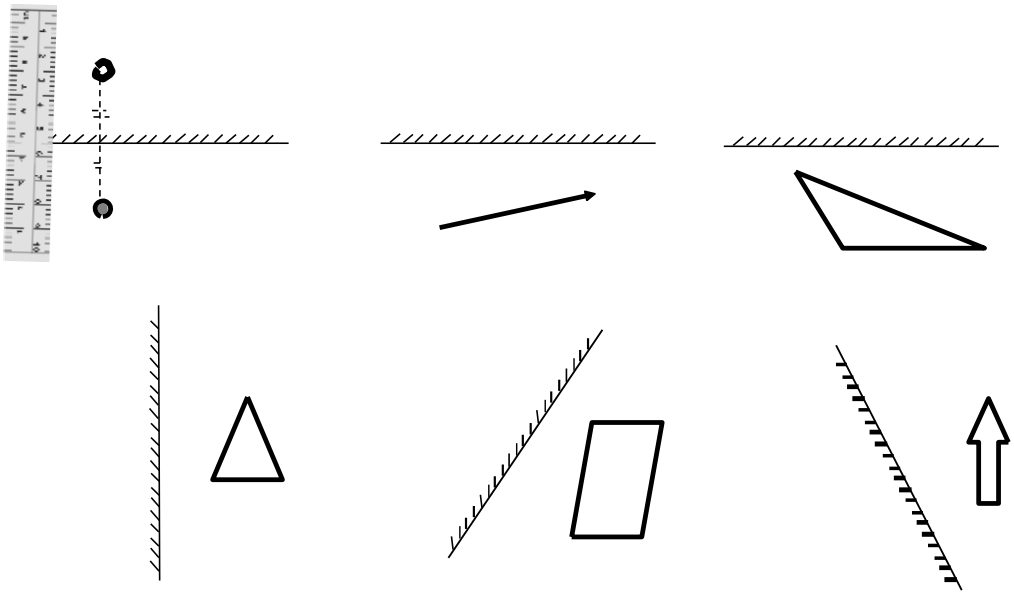

Finding the image

2.

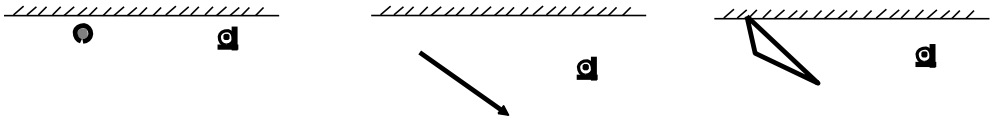

Finding the image and trace the ray from the object to the eye at 2 different points on the object

3.

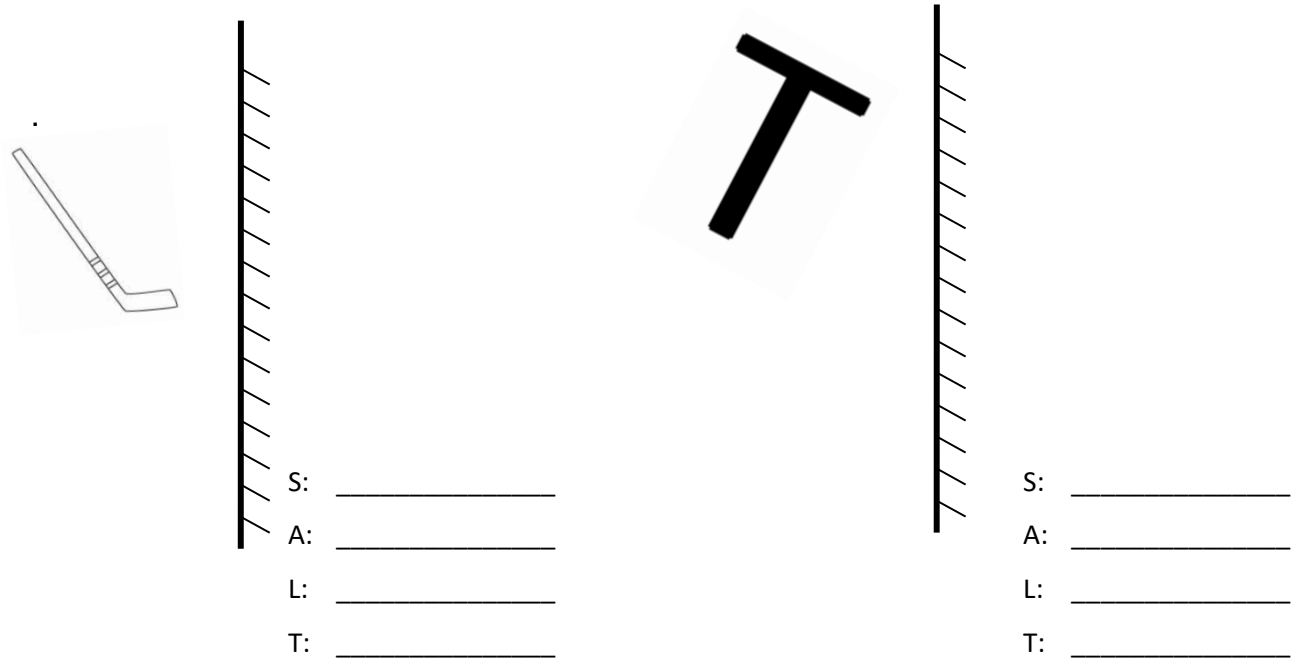

Determine the image for each of the following objects.

4. Identify the SALT for each image above.